Practice test 5

Total: 40 Marks

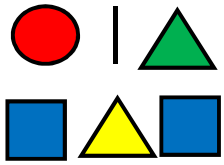

Repeat the pattern. (4)

_____ _____ _____

_____ _____ _____

2 1 6 2 1___ _____ _____ _____

5 2 7 4 5 2___ _____ _____ _____

Read the shape names and draw the correct shape. (4)

square	circle	rectangle	triangle

Circle the correct name for the shape and how it moves. (6)

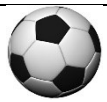	box cylinder ball	roll slide
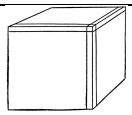	box cylinder ball	roll slide
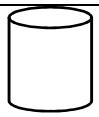	box cylinder ball	roll slide

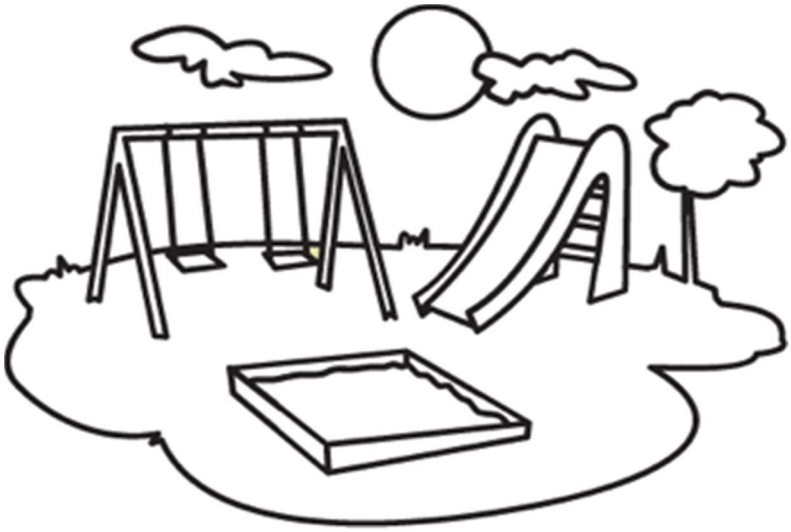

Draw the following objects according to the instructions. (6)

1. A child on the slide.
2. A cat to the right of tree.
3. A dog to the left of the swing.
4. A toy in the sandpit
5. A ball between the swing and the slide.
6. A bird above the tree.

Use the words to write how full the containers are. (3)

full	empty	half full
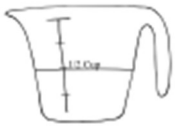	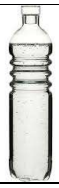	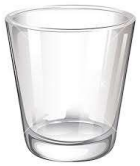

2.

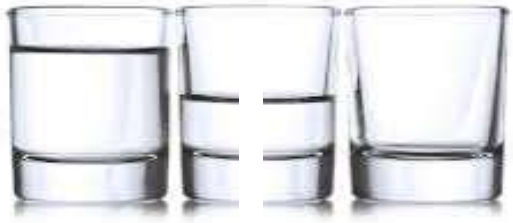

Circle the appropriate word to describe each glass. (4)

A B C

Glass B is | fuller | emptier | than glass C.

Glass B is | fuller | emptier | than glass A.

Glass C is the _____ . | fullest | emptiest |

Glass A is the _____ . | fullest | emptiest |

Follow the instructions for the container on the right. (3)

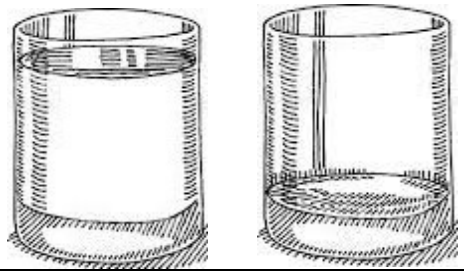	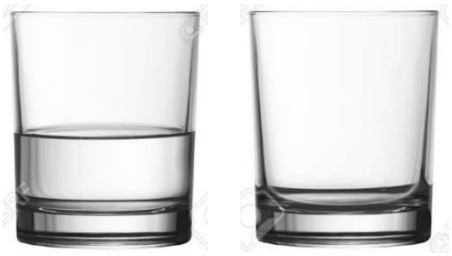	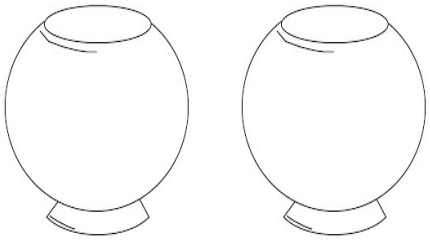
Make it emptier.	Make it equal.	Make it fuller.

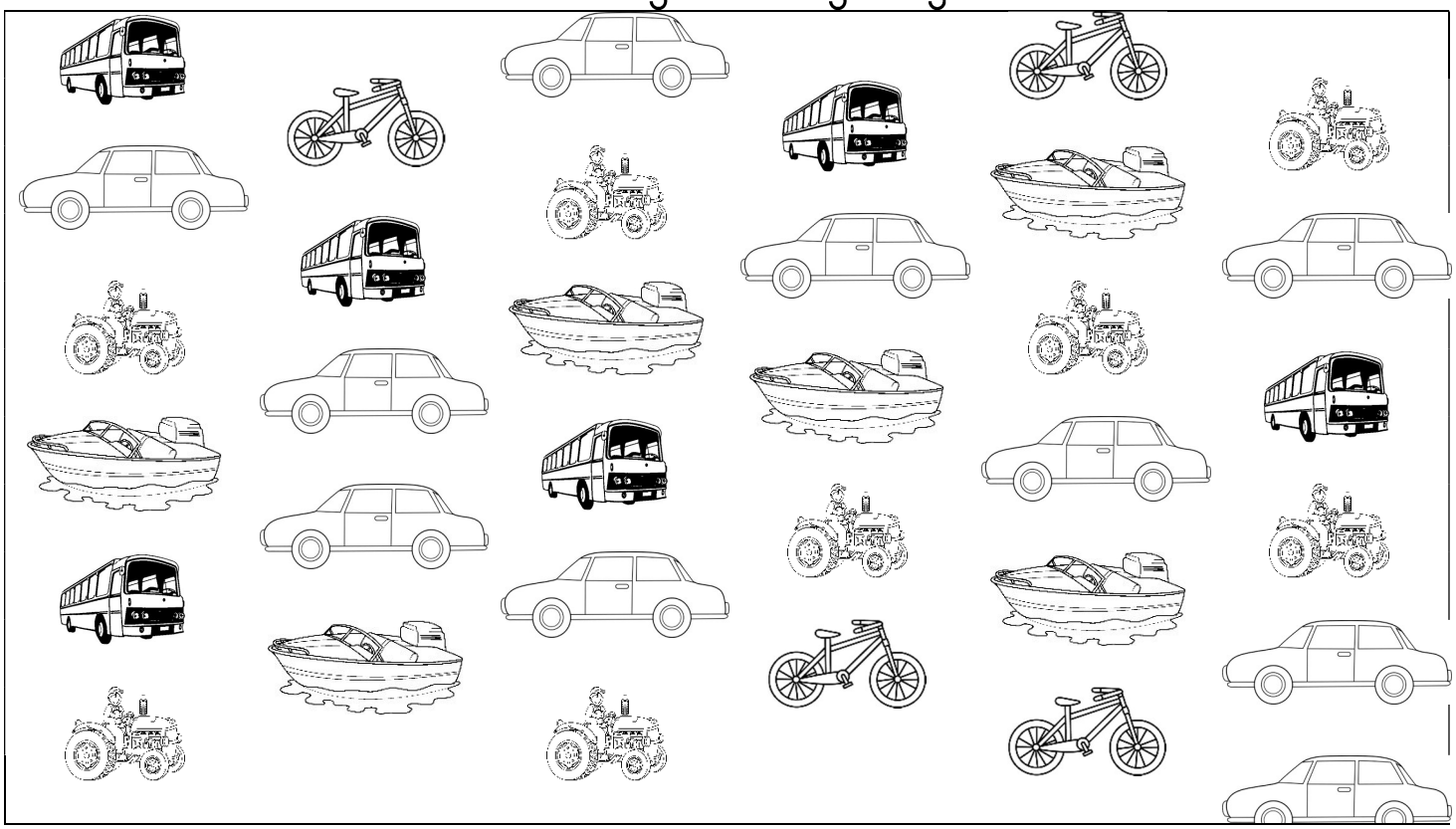

Colour: cars blue, buses red, boats yellow, bicycles green, tractors brown.

Fill in how much of each type of vehicle the kids see. (5)

	1	2	3	4	5	6	7	8	9	10

Circle the appropriate answers. (5)

Which vehicle is the most?	
Which vehicle is there least of?	
Which vehicles are equal in amount?	
There are four of which vehicle?	
Which vehicle is 2 less than the cars?	