Mathematics	Grade 1: Term 3	Task 1	
			10

Name _____

1. What type of sides does each shape have? <u>round sides</u> or <u>straight sides</u>. (4)

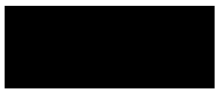	straight sides
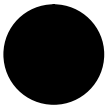	round side
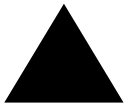	straight sides
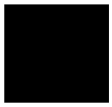	straight sides

2. Choose the correct name and how it moves. (6)

ball	cylinder	box

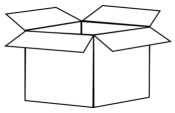	box	roll slide
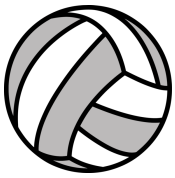	ball	roll slide
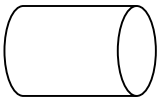	cylinder	roll slide