Mathematics	Grade 1: Term 3	Task 1	
			10

Name _____

1. What type of sides does each shape have? **round sides** or **straight sides**. (4)

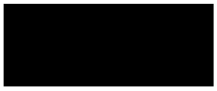	
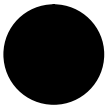	
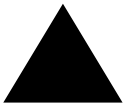	
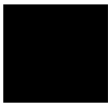	

2. Choose the correct name and how it moves. (6)

ball	cylinder	box

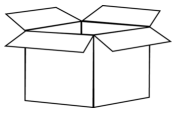		roll slide
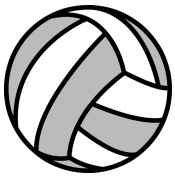		roll slide
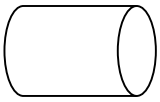		roll slide