Mathematics	Grade 1	Task 2

Name _____ 10

Draw the line of symmetry. (5)

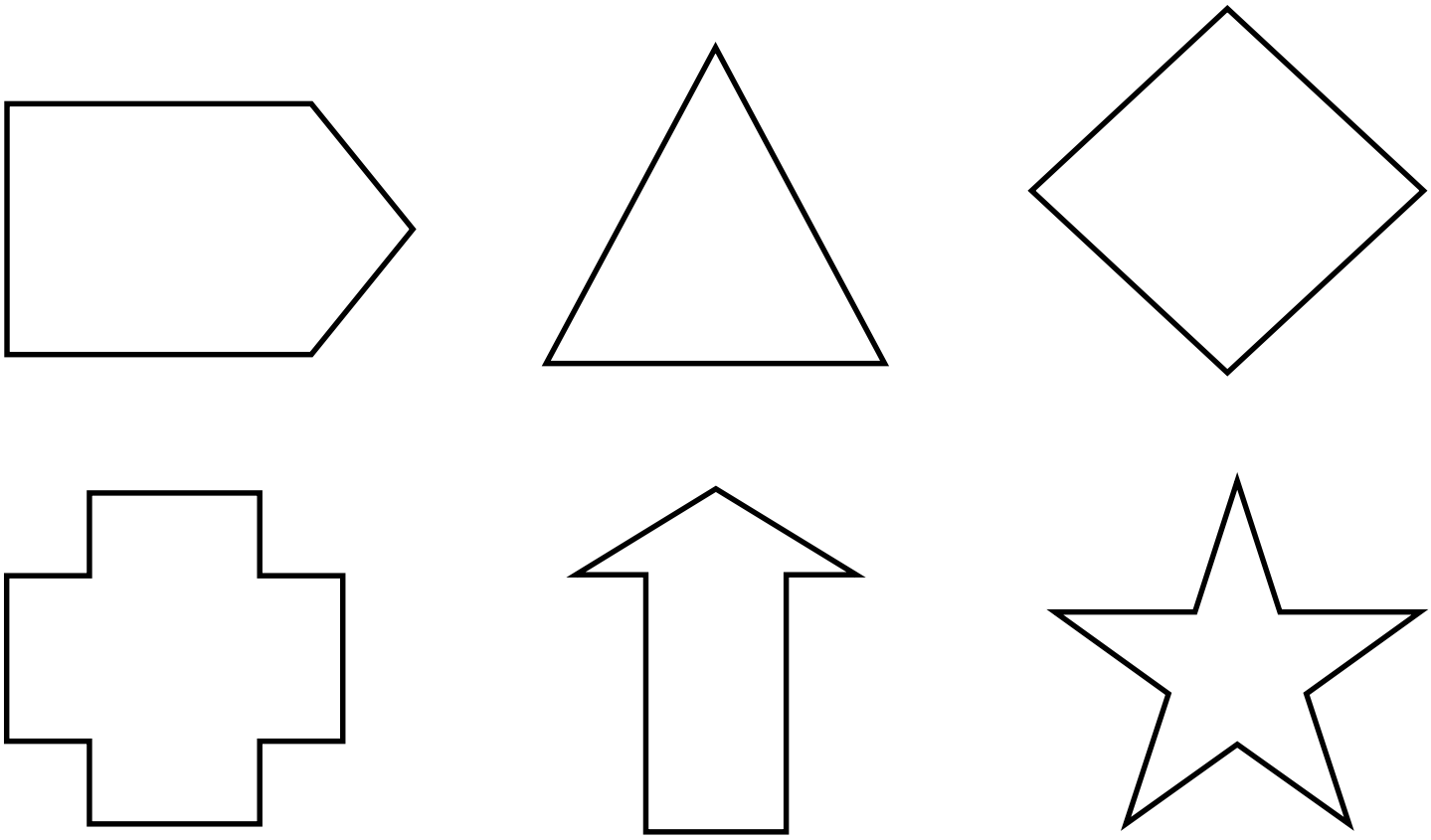

Complete the other half of the drawing. (4)

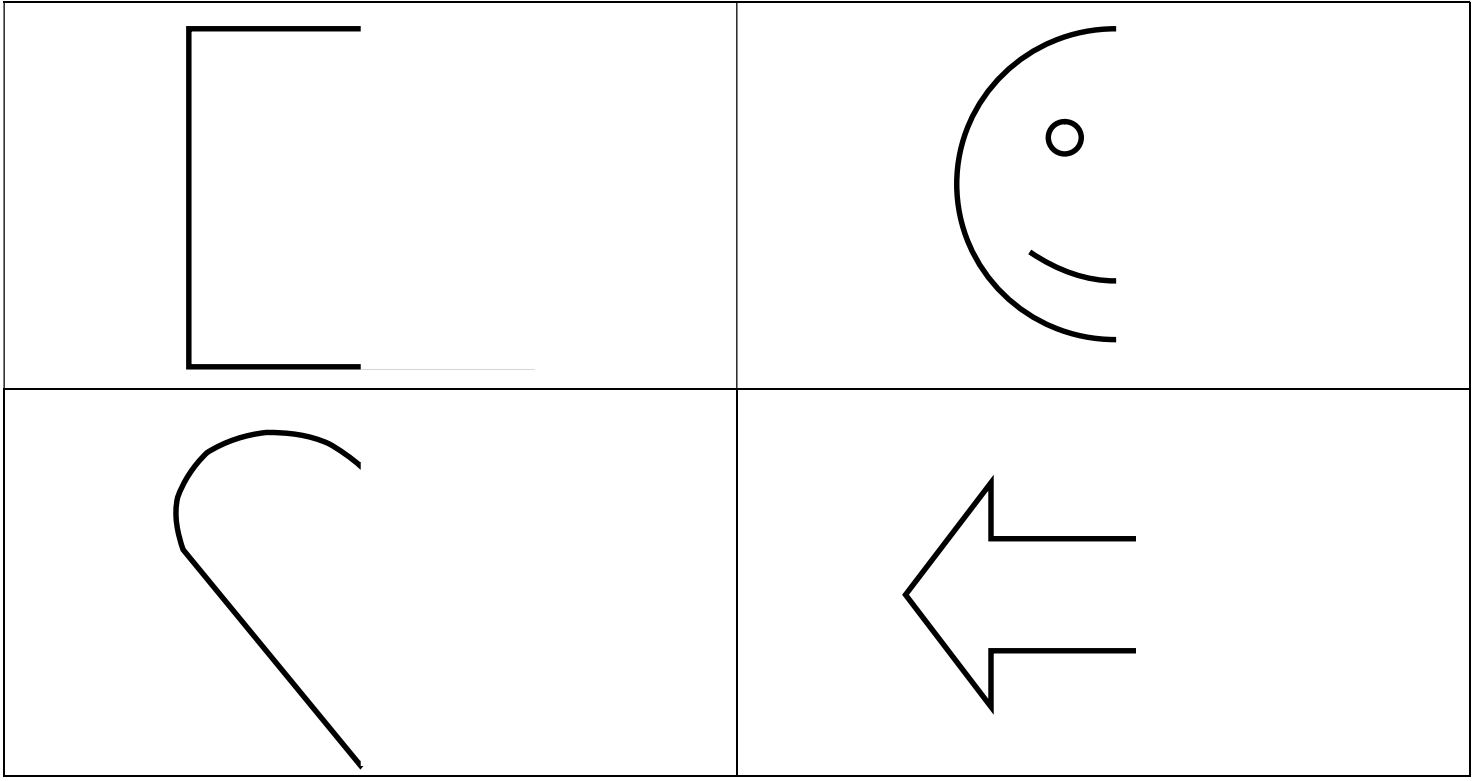